PrimaryTools.co.uk

Key stage 1

Mathematics booklet

2007

Name

Score

Level and grade

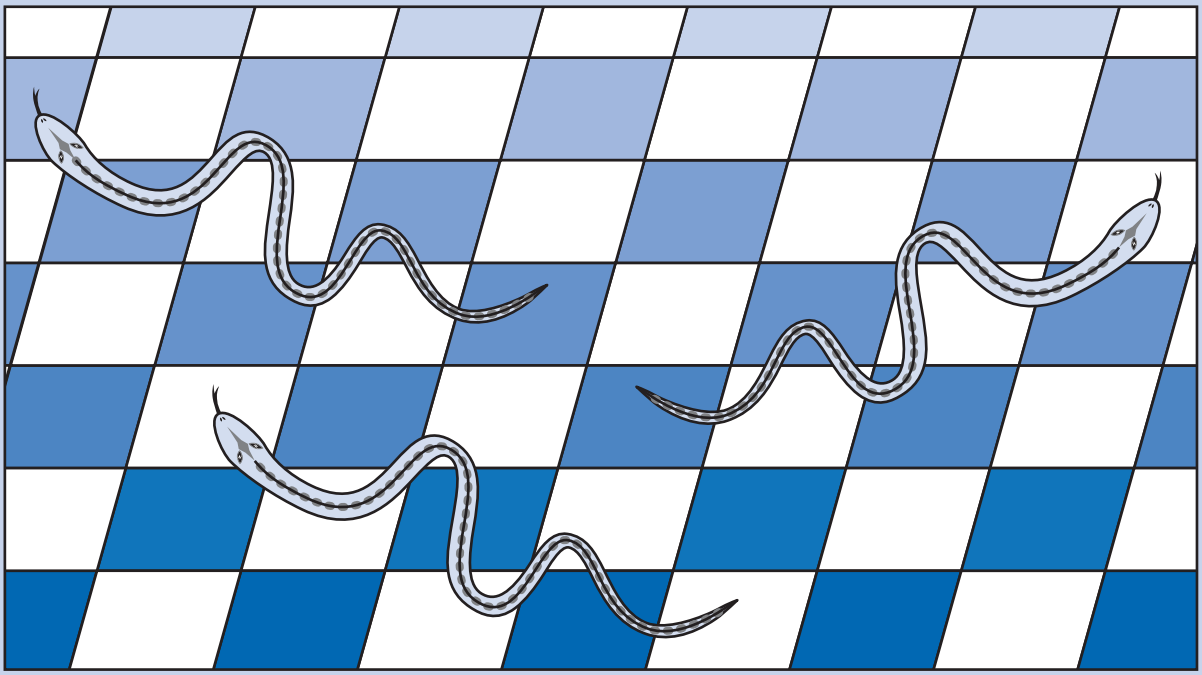

Level 2

PrimaryTools.co.uk

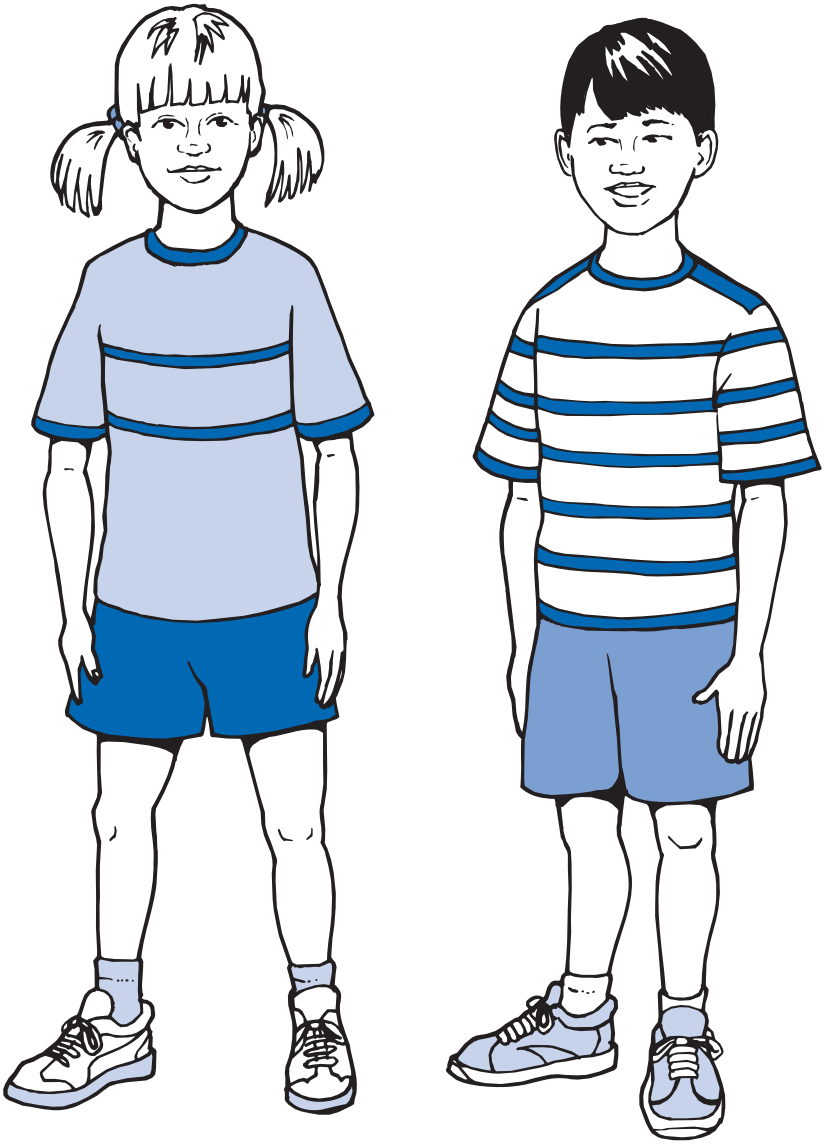

Anna Lee

PrimaryTools.co.uk

Practice question

a

b

PrimaryTools.co.uk

2

pentagon

rectangle

triangle

square

C

3

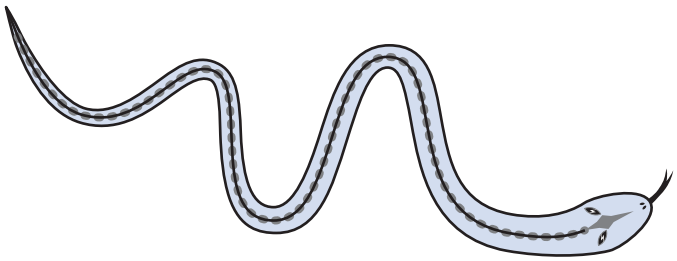

children

d

4

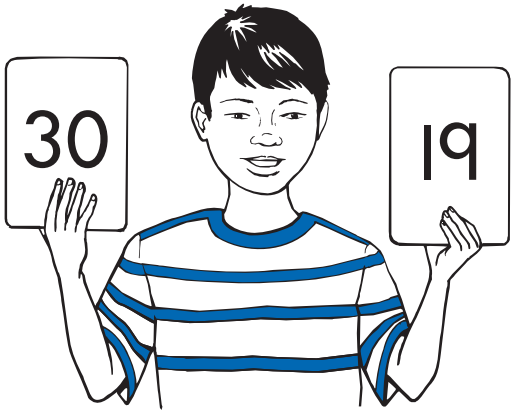

e

5

1 metre

1 centimetre

1 kilogram

1 litre

f

PrimaryTools.co.uk

Practice question

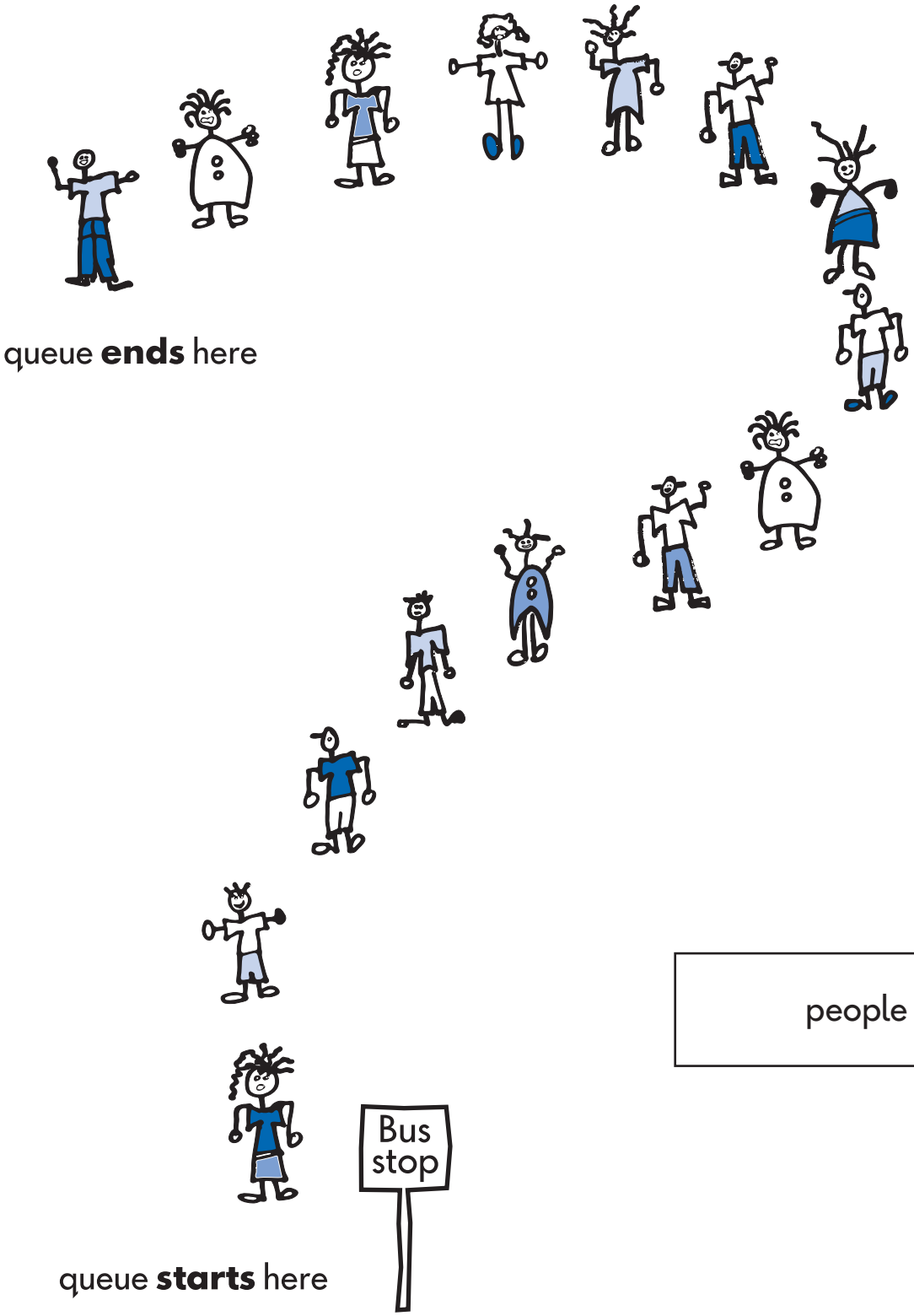

How many people are in this queue?

people

PrimaryTools.co.uk

PrimaryTools.co.uk

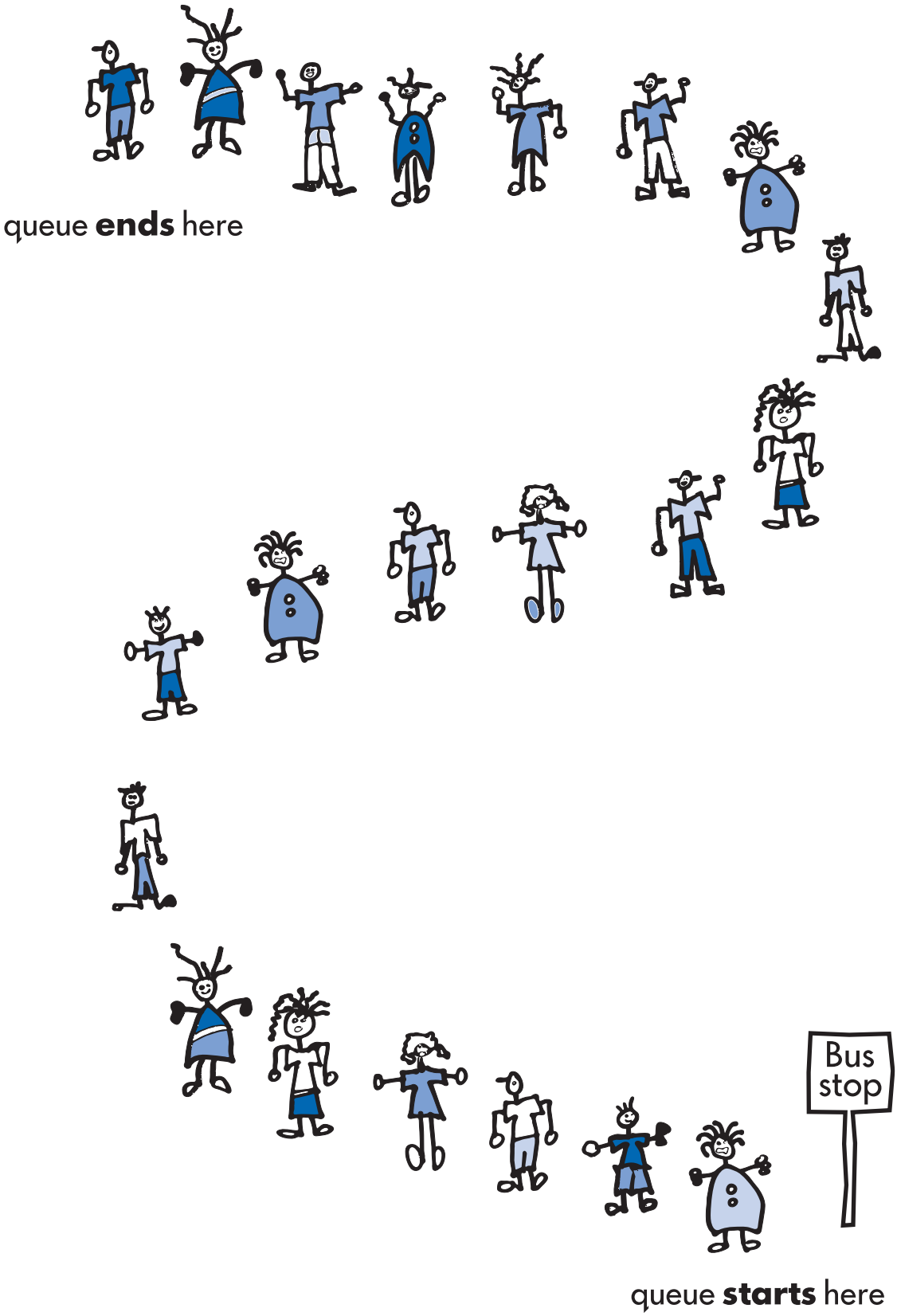

6 Draw a ring around the person who is **11th** in the queue.

PrimaryTools.co.uk

7 Write the answer.

$$7 + 5 + 7 =$$

8 Look at these signs.

+	=	−

Write a sign in each box to make this correct.

18 ☐ 7 ☐ 11

PrimaryTools.co.uk

PrimaryTools.co.uk

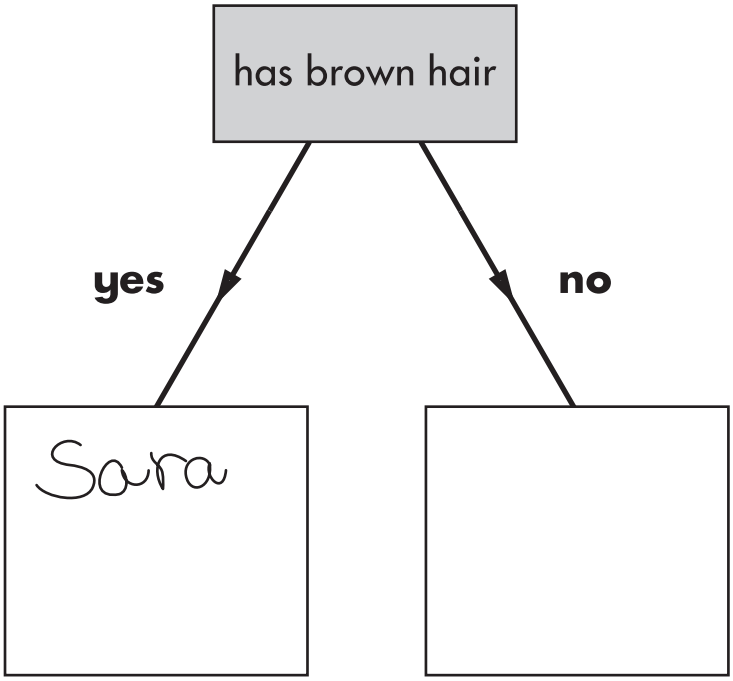

9 Anna made this table.

name	has brown hair
Sara	yes
Lee	no
Anna	no
Carl	yes

Write each child's name in the correct box to sort them.

One name is done for you.

PrimaryTools.co.uk

10 Write numbers in the boxes to make these correct.

$$3 + \square = 8$$

$$\square + 5 = 9$$

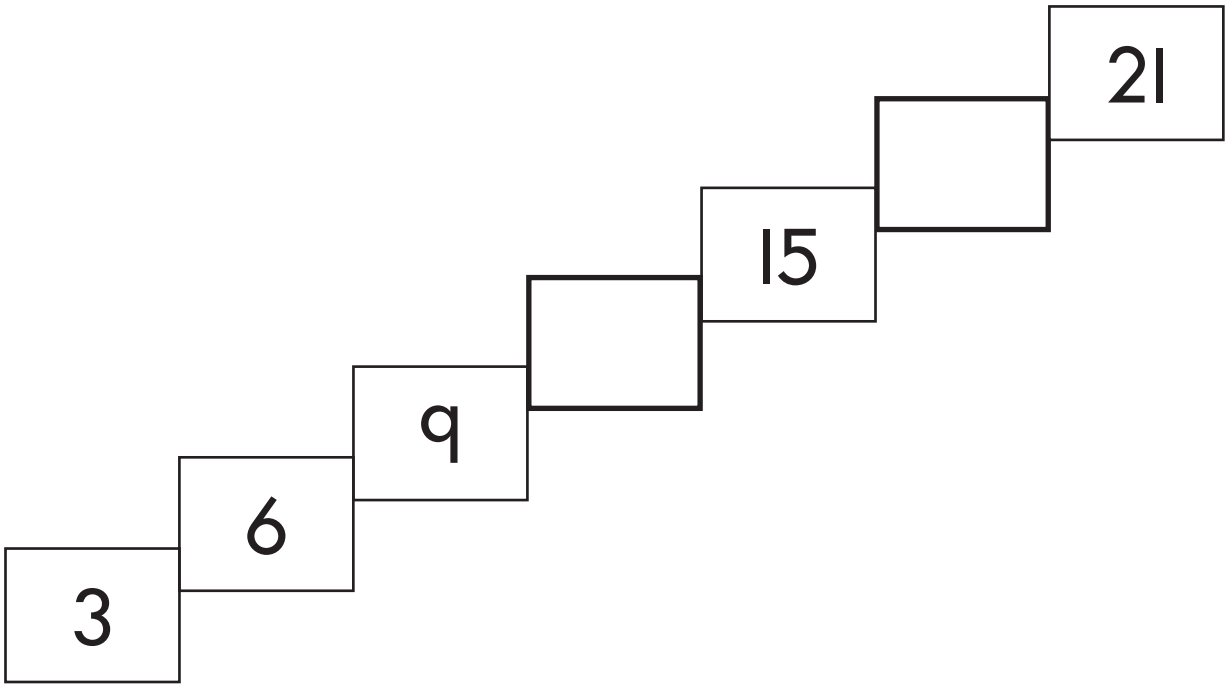

11 Write the missing numbers in this pattern.

PrimaryTools.co.uk

12 This sentence is correct.

10 is less than **12** ✓

Two of these sentences are correct.

Tick (✓) them.

19 is more than **36**

28 is less than **52**

50 is more than **15**

45 is less than **23**

PrimaryTools.co.uk

PrimaryTools.co.uk

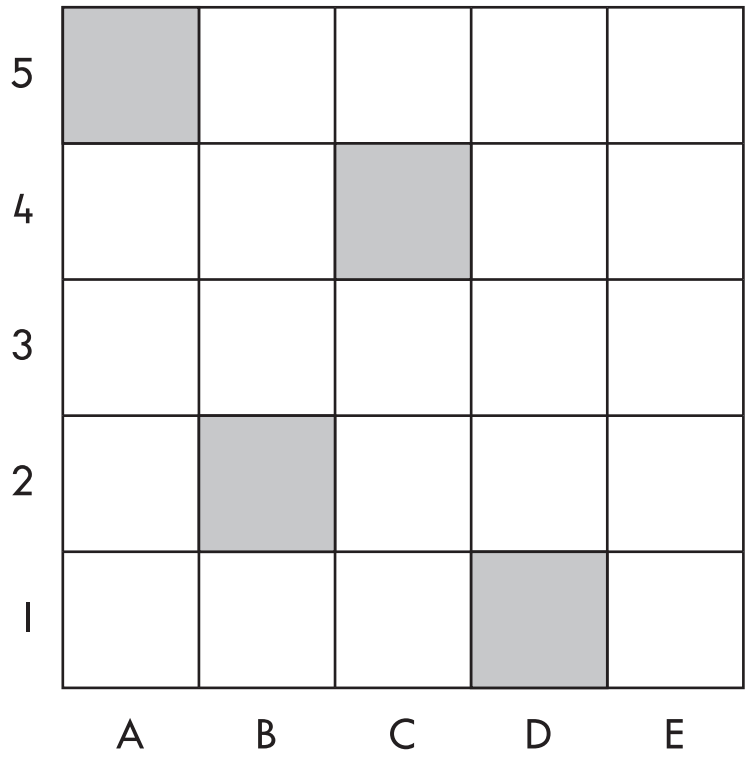

13 Look at this grid.

Some squares are grey.

Write which squares are grey.

One is done for you.

A5

PrimaryTools.co.uk

PrimaryTools.co.uk

14 Write the answer.

$$6 \times 2 =$$

15

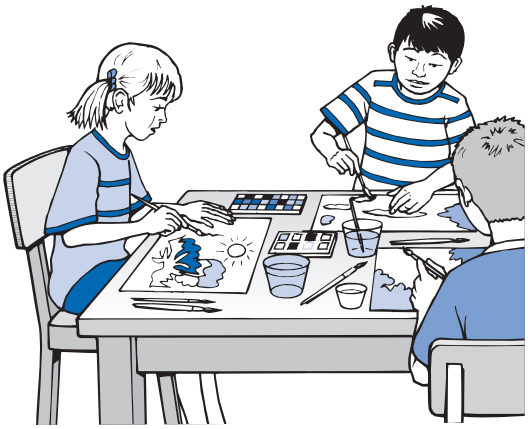

There are **29** children.

5 children are painting.

How many children are **not** painting? children

PrimaryTools.co.uk

PrimaryTools.co.uk

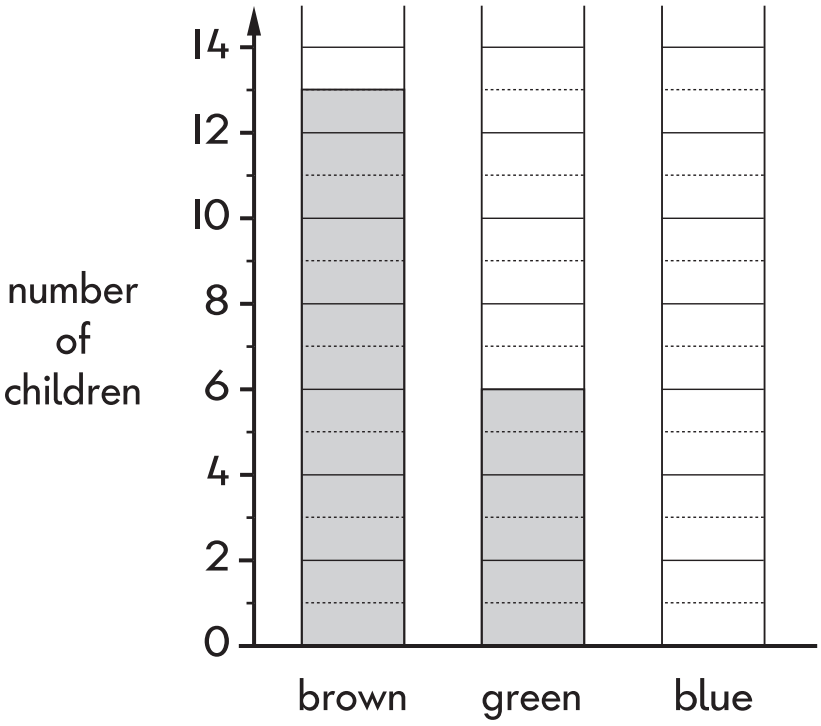

16 Class 2 make a graph.

Our eye colours

a **5** children have **blue** eyes.

Show this on the graph.

b **More** children have **brown** eyes than **green** eyes.

How many more? children

PrimaryTools.co.uk

PrimaryTools.co.uk

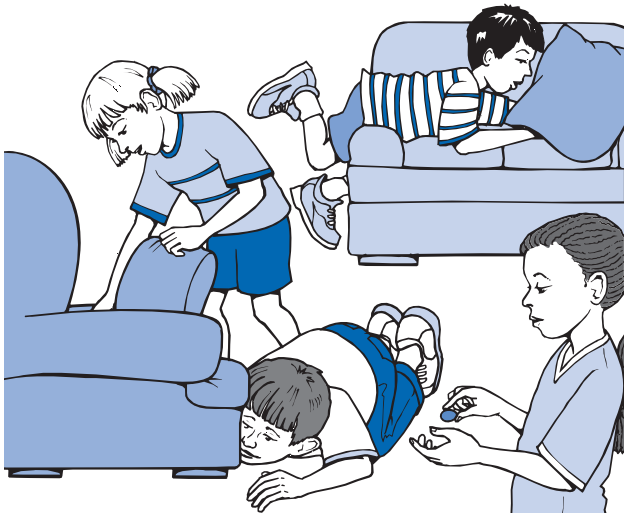

17 Anna's mum hides some chocolate eggs.

Sara finds	**10**	eggs
Carl finds	**13**	eggs
Lee finds	**11**	eggs
Anna finds	**12**	eggs

How many eggs do they find altogether?

Show how you work it out in the box.

eggs

PrimaryTools.co.uk

PrimaryTools.co.uk

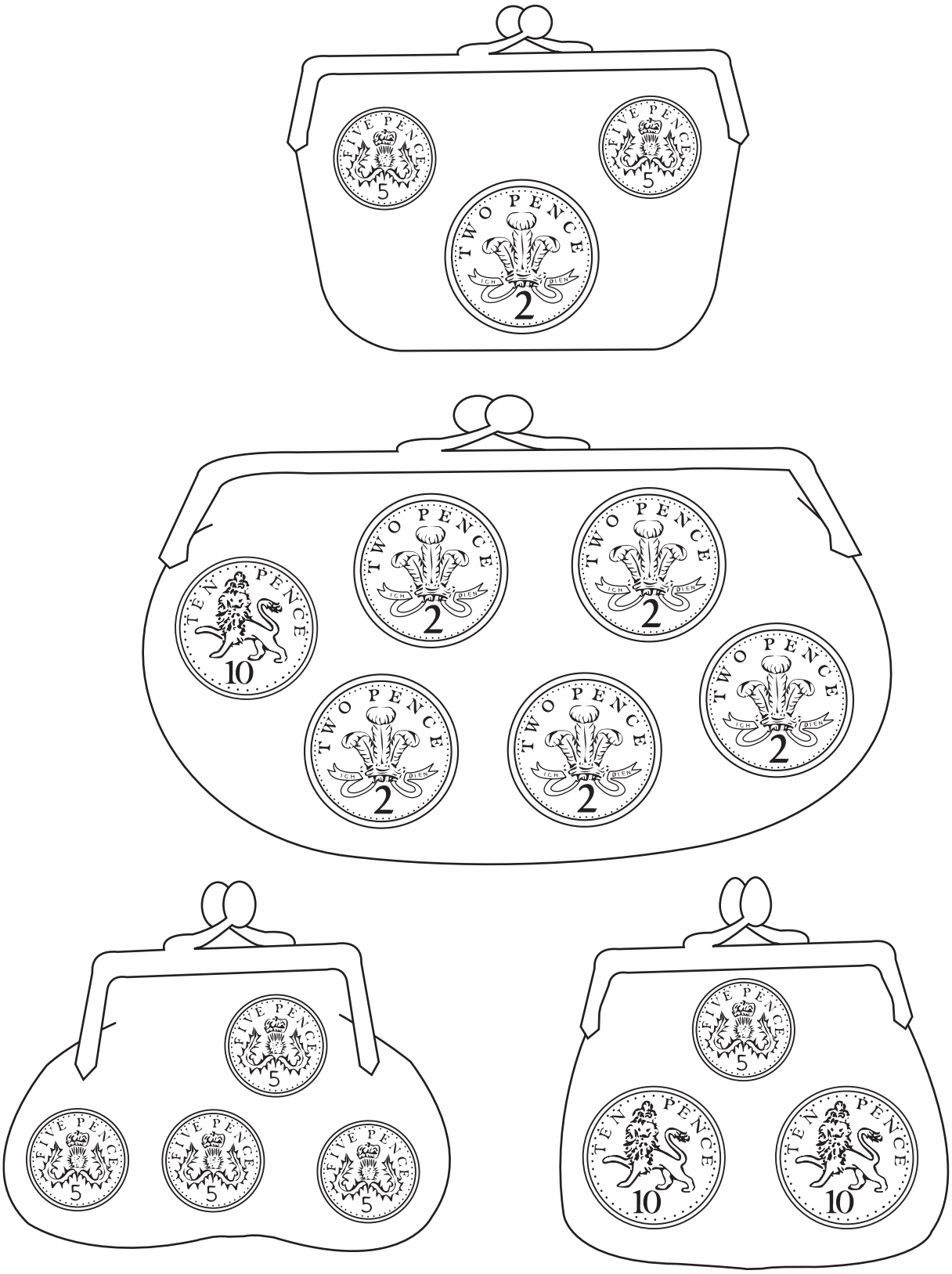

18 **Two** purses hold the **same** amount of money.

Tick (✓) them.

PrimaryTools.co.uk

PrimaryTools.co.uk

19 Lee buys **two** of these things to eat.

He spends **£1** altogether.

Tick (✓) the **two** things he buys.

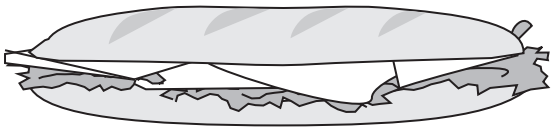

70p

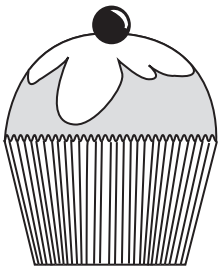

40p

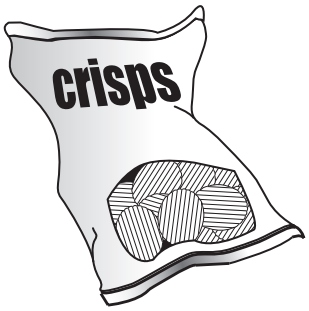

50p

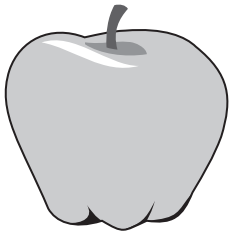

30p

PrimaryTools.co.uk

PrimaryTools.co.uk

20 Write each number in the correct box.

One is done for you.

~~33~~ 17 12 28

rounds to **10**	rounds to **20**	rounds to **30**
		33

PrimaryTools.co.uk

21 Write the total.

$$24 + 68 =$$

22

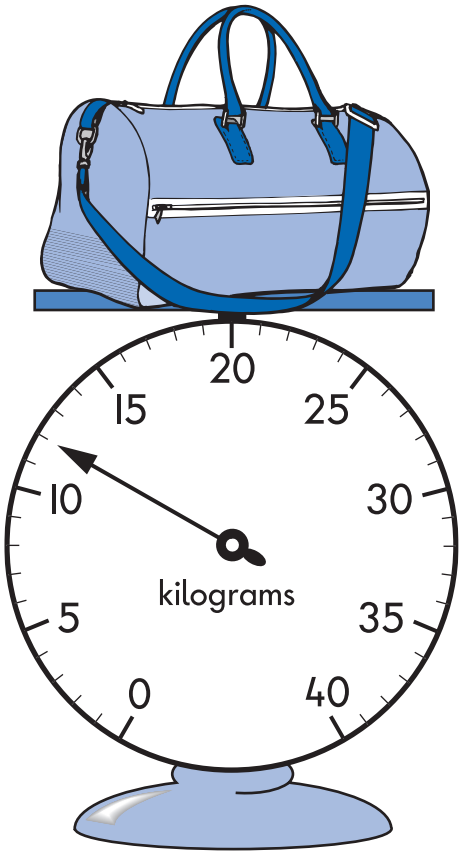

How much does the bag weigh?

kilograms

PrimaryTools.co.uk

23 Here is a pattern of lines.

Draw the missing line in the pattern.

Use a ruler.

2 cm	
4 cm	
6 cm	
cm	
10 cm	

PrimaryTools.co.uk

24 Write the answer.

$$75 - 43 =$$

25

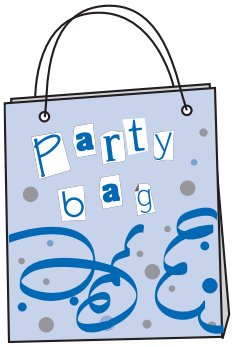

Anna has **50** pencils.

She puts **5** pencils in each party bag.

How many bags does she put pencils in?

bags

PrimaryTools.co.uk

26 This number line goes up in tens.

Write the correct number in each box.

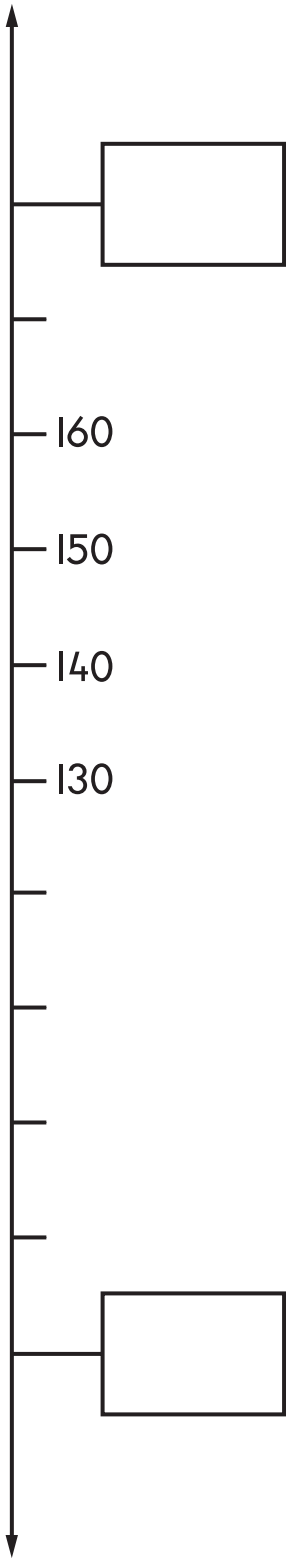

27 Look at this toy car.

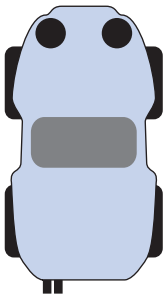

Lee turns the car one quarter turn.

Tick (✓) the picture which shows how the car looks **after** the turn.

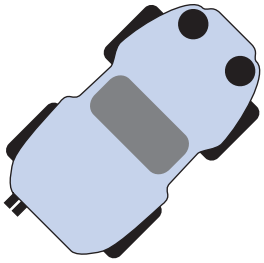

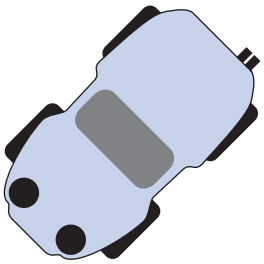

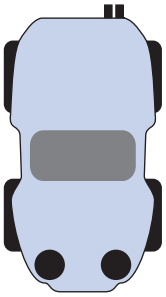

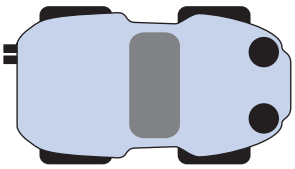

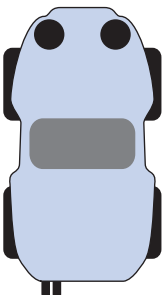

PrimaryTools.co.uk

28 Write the missing numbers in each of these patterns.

count
in steps of **2**

39

count
in steps of **5**

38	43		53

PrimaryTools.co.uk

PrimaryTools.co.uk

© Qualifications and Curriculum Authority 2007

STA/13/6086/e

PrimaryTools.co.uk